KENDRIYA VIDYALAYA SANGATHAN

REGIONAL OFFICE - BHOPAL

CLASS – V **CBT - AUGUST** **SUBJECT – MATHS**

Syllabus covered - The Fish Tale, Shapes and Angles, How Many Squares?

Q.1 Rohit baked 2000 cookies. He sold 600 of them and gave the rest equally to 20 of his friends. How many cookies each of his friend receive?

(a) 18 (b) 70 (c) 80 (d) 1400

Ans (b) 70

Feedback : 2000-600=1400, 1400/20 = 20

Q.2

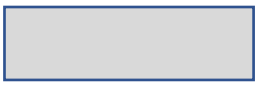

Name the four sided closed shape whose opposite sides are equal and all the angles are right angles.

(a) Rectangle (b) Triangle (c) Circle (d) Oval

Ans (a) Rectangle

Feedback :

Q.3 Name the angle which measures between 0° and 90°.

(a) An obtuse angle (b) An acute angle

(c) Right angle (d) Straight angle

Ans (b) An acute angle

Feedback : angle which measures between 0o and 90o is called An acute angle.

Q.4 Fraction is a _____

(a) part of whole (b) circle

(c) earth (d) computer

Ans (a) part of whole

Feedback : Fraction is a part of whole

Q.5 How many notes of 500 will be there in 1 Lakh.

(a) 100 (b) 200

(c) 50 (d) 1000

Ans (b) 200

Feedback : 1,00,000/500 = 200

Q.6

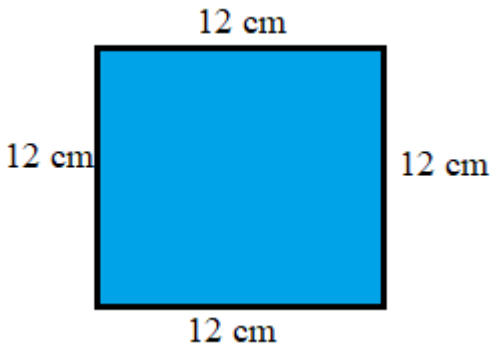

What will be the perimeter of the figure :

(a)24 cm (b) 48 cm

(c) 36 (d) 144 cm

Ans (b) 48 cm

Feedback : 12cm+12cm+12cm+12cm =48cm

Q.7 Name the angle which the hands of clock will make at 9:30.

(a) An obtuse angle (b) An acute angle

(c) Right angle (d) Straight angle

Ans (a) An obtuse angle

Feedback : 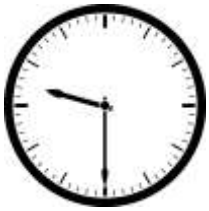

Q.8

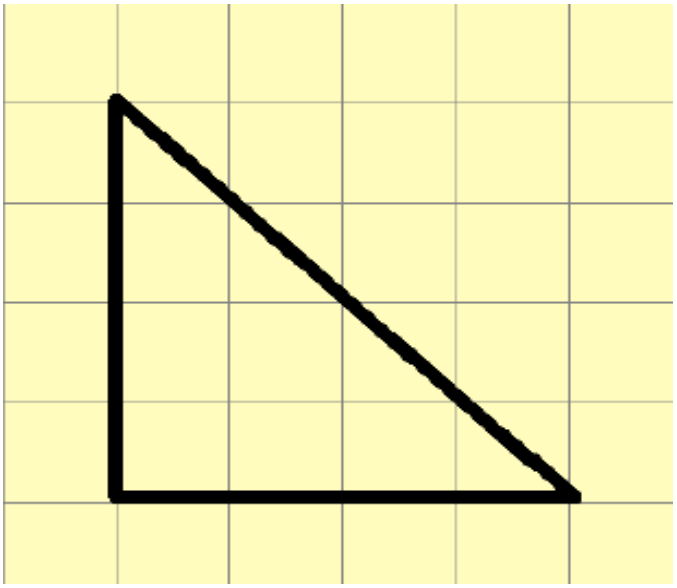

the area of the following figure will be

(a) 16 Square cm (b) 12 Square cm

(c) 8 Square cm (d) 6 Square cm

Ans (c) 8 Square cm

Feedback : 6 full square + 4 half square= 6+2 = 8square cm

Q9. Raju ate 3 parts of a pizza and left 5 parts for his sister. How much portion did his sister get?

(a) $\frac{1}{2}$ (b) $\frac{3}{5}$

(c) $\frac{3}{4}$ (d) $\frac{5}{8}$

Ans (d) $\frac{5}{8}$

Feedback : total 5+3=8 equal parts, and his sister got 5 parts

Q.10 $\frac{2}{3}\ of\ 15\ is$ _____

(a) 10 (b) 5 (c) 30 (d) 20

Ans (a) 10

Feedback : $\frac{1}{3}$ *of 15 is 15/3 = 5, so* $\frac{2}{3}$ *will be* $5 + 5 = 10$

KENDRIYA VIDYALAYA SANGATHAN

REGIONAL OFFICE - BHOPAL

CLASS – V **CBT - AUGUST** **SUBJECT – EVS**

Syllabus covered - From Tasting To Digesting, Mangoes Round The Year, Seeds and Seeds, Every Drop Counts

Observation and Reporting

1.

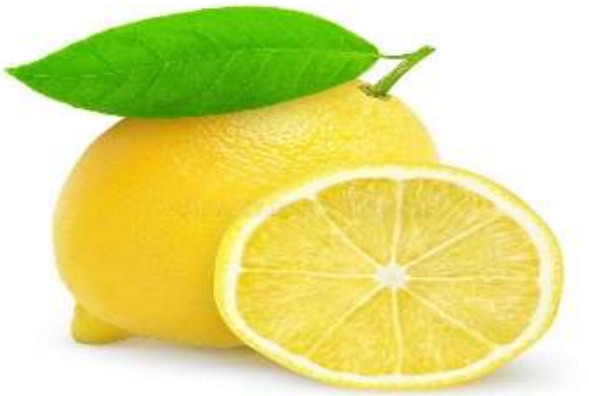

Taste of this fruit –

a) sweet c) sour

D) spicy d) bitter

Ans c) sour

Feedback : Taste of lemon is sour

2.

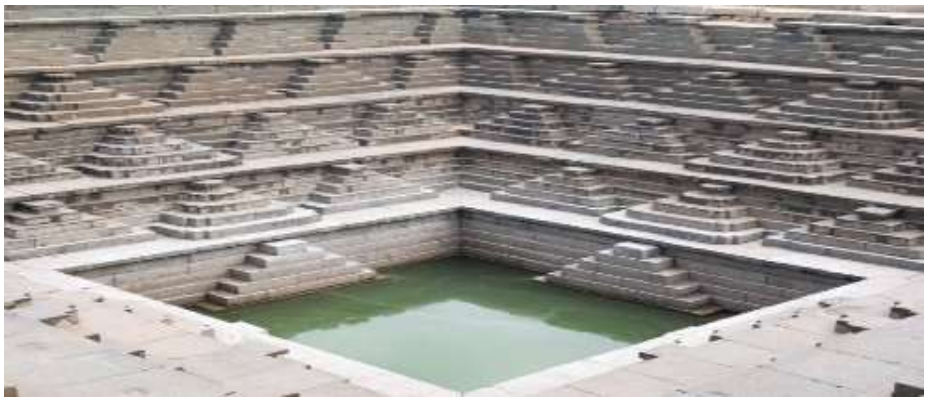

Observe this picture and name the source of water in Rajasthan –

a) well

b) pond

c) river

d) stepwell

Ans d) stepwell

Feedback :It is a picture of stepwell

3. Name the item which is not used for preparing pickle:

a) Mango

b) Turmeric

c) Lemon

d) Potato

Ans d) Potato

Feedback : Mango, lemon and turmeric are used for for preparing pickle.

4.

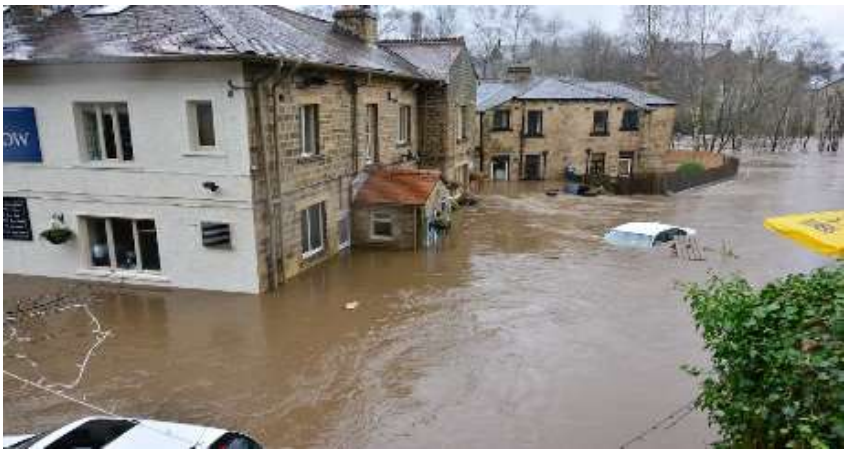

Which natural calamity is seen here -

a) flood

c) earthquake

b) fire d) accident

Ans a) flood

Feedback : It is a picture of flood

Identification and classification

1. Identify the festival related to water-
   1) Chatth puja 3) Christmas
   2) Diwali 4) Eid

Ans 1) Chatth puja

Feedback : Chatth puja is the festival related to water

2. Reeta tasted a food item that brought tears to her eyes. Which specific food item did she taste?
   1) Jaggery (Gud) 3) Sugar
   2) Chilly powder 4) Salt

Ans 2) Chilly powder

Feedback : Chilly powder is very spicy so she tasted it

3. Name the dish prepared by Raw mango-
   1) pickle 3) Amchoor
   2) chutney 4) All of these

Ans 1) pickle

Feedback : Pickle is prepared by raw mangoes.

4. Plants need these to grow –

   1) Air, water, sunlight 3) None of these

   2) Glucose, sand, cooldrink 4) All of these

Ans 1) Air, water, sunlight

Feedback : Plants need Air, water, sunlight to grow.

Discovery of facts

1. Which type of seeds are used for sprout chat?
   a) moong b) Methidana (Fenugreek)
   c) Chana d) all of these

Ans d) all of these

Feedback : sprout chat is prepared by mixture all above seeds.

2. Which state is famous for Mamidi Tandra?
   a) Tamil Nadu b) Himachal Pradesh
   b) Madhya Pradesh d) none of these

   Ans a) Tamil Nadu

   Feedback : Tamil Nadu state is famous for Mamidi Tandra